Name: _____

CHAPTER 12 Counting On and Counting Back

Lesson 1 Counting On to 10

Read and color.

1 Which number comes after 7?

6	5	8	4

2 Which number comes before 1?

10	0	2	11

3 Which number comes after 4?

5	1	3	2

4 Which number comes after 8?

7	0	1	9

© 2012 Marshall Cavendish International (Singapore) Private Limited. Copying is permitted; see page ii.

Name: _____

How many more to make 10? Count and write.

1

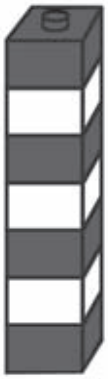

2

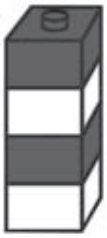

3

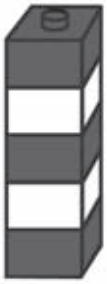

4

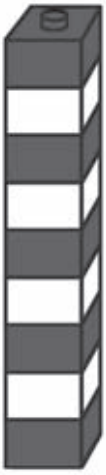

5

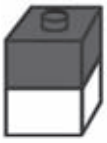

6

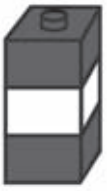

© 2012 Marshall Cavendish International (Singapore) Private Limited. Copying is permitted; see page ii.

Name: _____

How many more to make 10? Count and write.

1

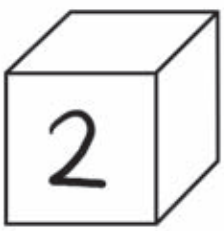

2

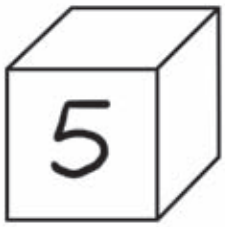

3

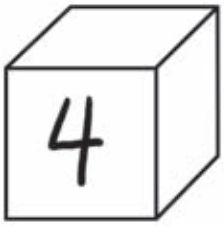

4

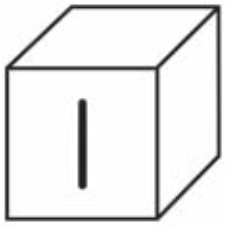

5

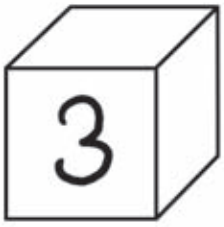

6

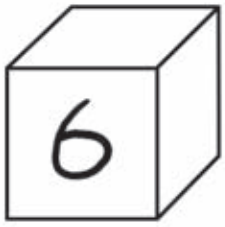

© 2012 Marshall Cavendish International (Singapore) Private Limited. Copying is permitted; see page ii.

Name: _____

Lesson 2 Counting Back Using Fingers

Look at the picture. Count and write.

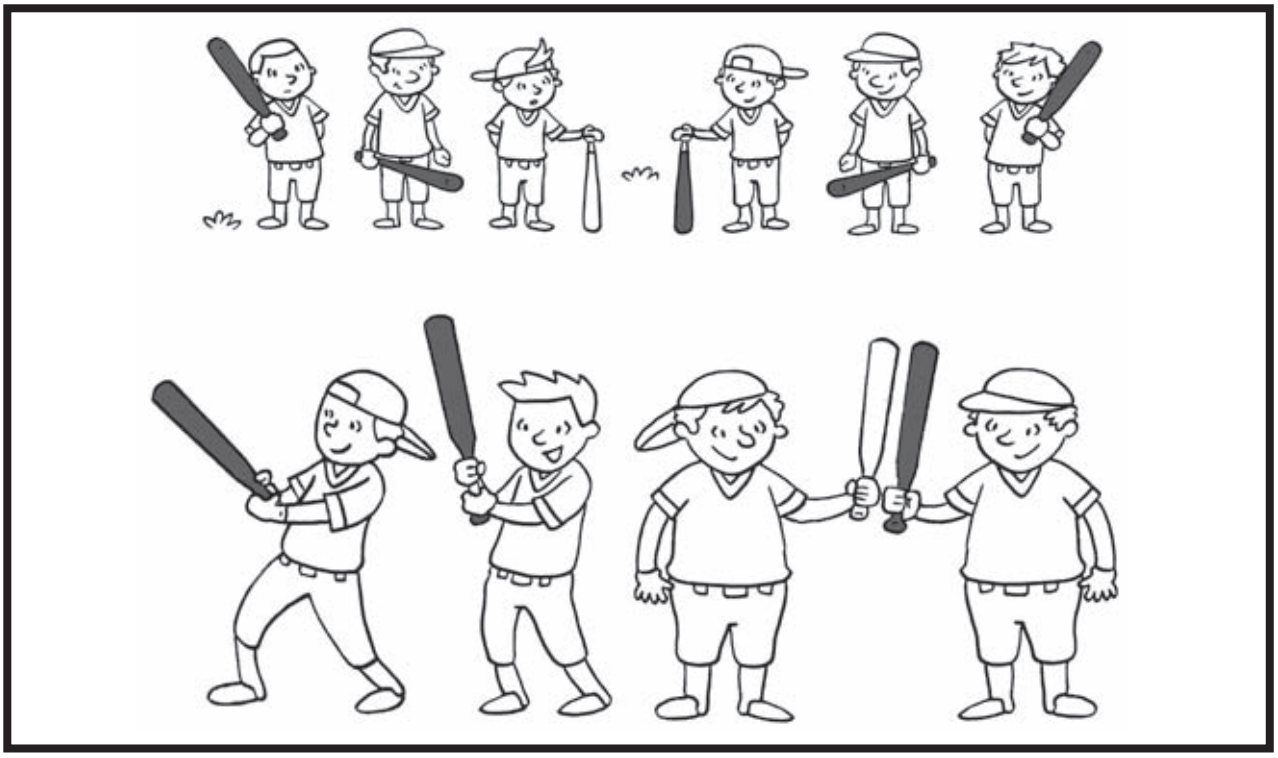

1. How many boys are there in all? _____

2. How many big boys are there in all? _____

3. How many small boys are there in all? _____

4. How many bats are there in all? _____

5. How many 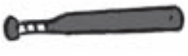 are there in all? _____

6. How many 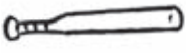 are there in all? _____

© 2012 Marshall Cavendish International (Singapore) Private Limited. Copying is permitted; see page ii.

Name: _____

Color, count, and write.

1

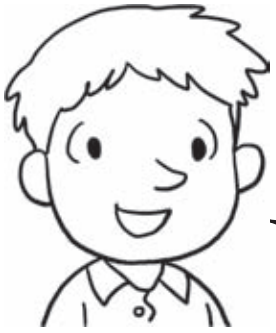

There are 10 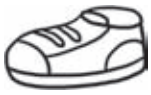 and 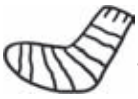 .

There is 1 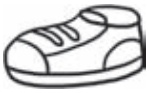 so color 1 ◯.

◯ ◯ ◯ ◯ ◯ ◯ ◯ ◯ ◯ ◯

How many ◯ left? _____

How many 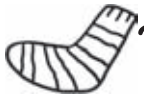 ? _____

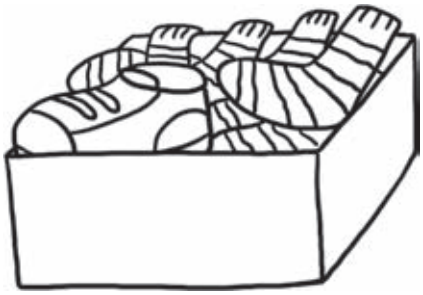

2

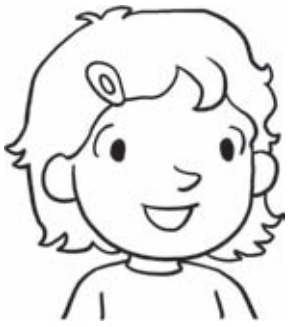

There are 10 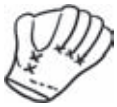 and 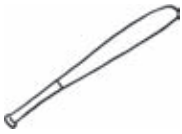 .

There are 6 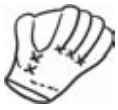 so color 6 ◯.

◯ ◯ ◯ ◯ ◯ ◯ ◯ ◯ ◯ ◯

How many ◯ left? _____

How many 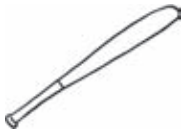 ? _____

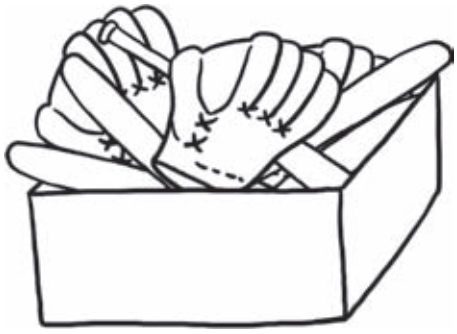

© 2012 Marshall Cavendish International (Singapore) Private Limited. Copying is permitted; see page ii.

Name: _____

Lesson 3 Finding Differences Using Fingers

Which has more? Which has fewer?
Color *more* or *fewer*.

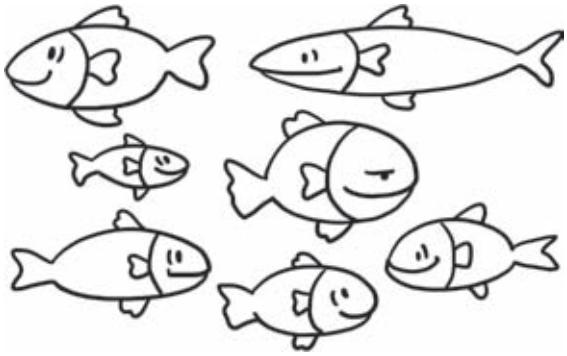

more	fewer

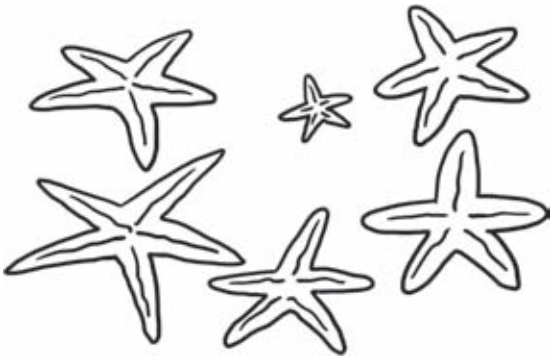

more	fewer

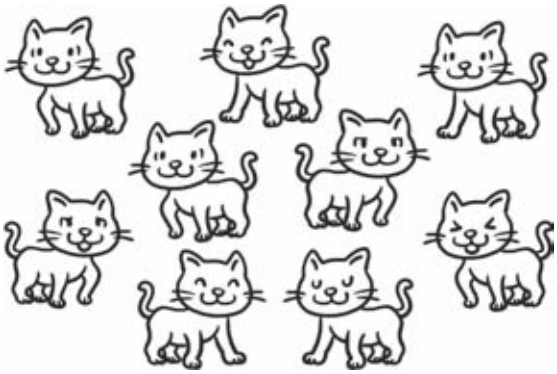

more	fewer

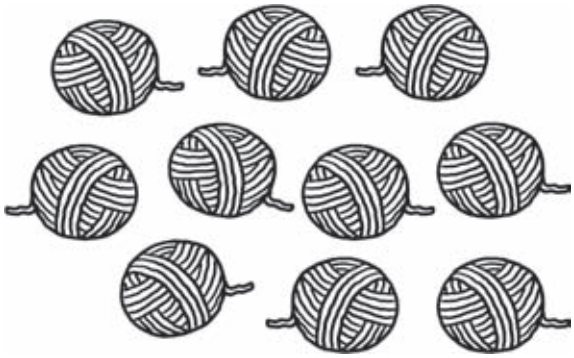

more	fewer

© 2012 Marshall Cavendish International (Singapore) Private Limited. Copying is permitted; see page ii.

Name: _____

Look at the picture. Count.

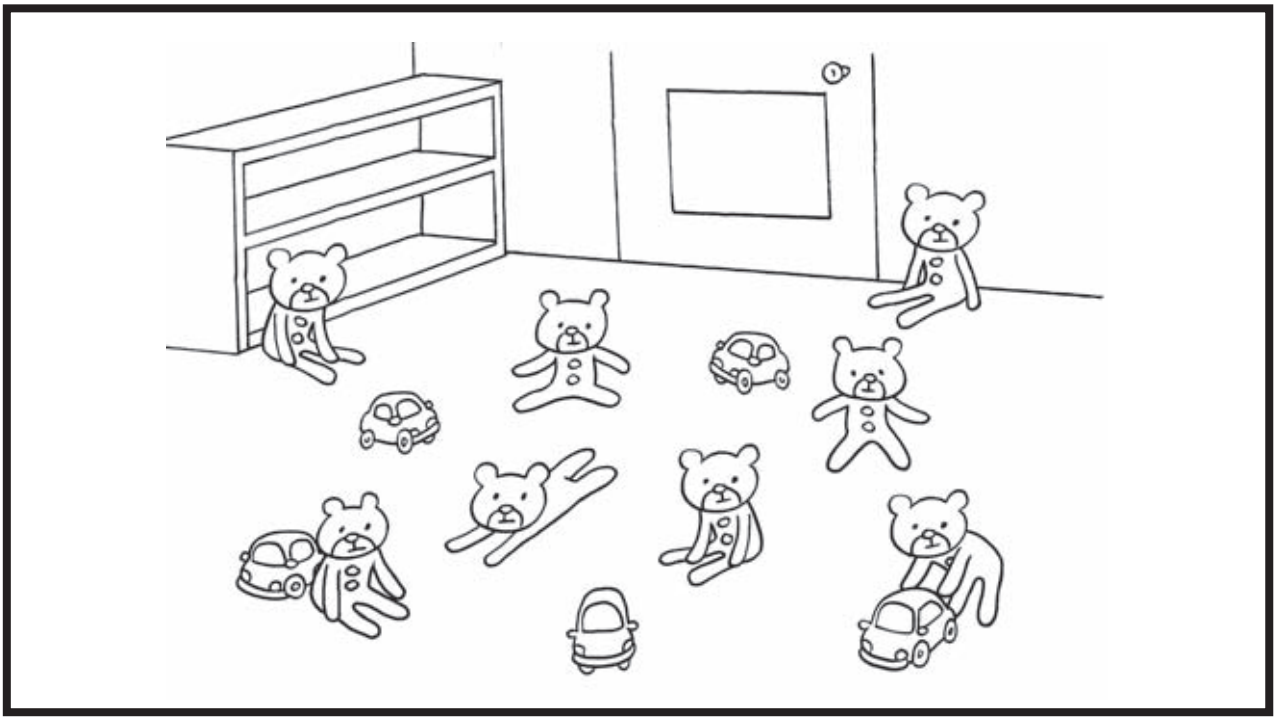

Color.

Are there more 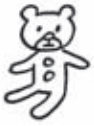 or 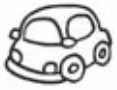 ?

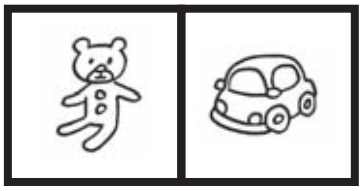

Are there fewer 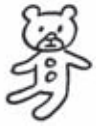 or 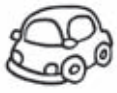 ?

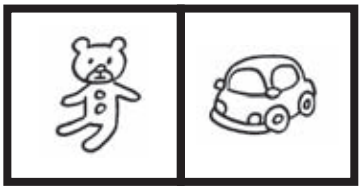

Write.

How many more 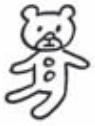 are there? _____

How many fewer 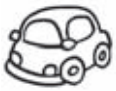 are there? _____

© 2012 Marshall Cavendish International (Singapore) Private Limited. Copying is permitted; see page ii.