Name: _____

CHAPTER 2 Numbers to 10

Lesson 1 All About 6

Which shows 6? Color.

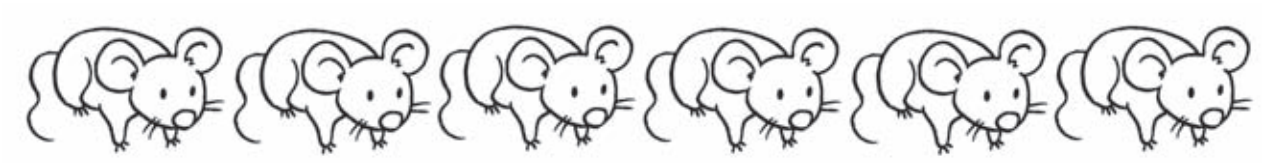

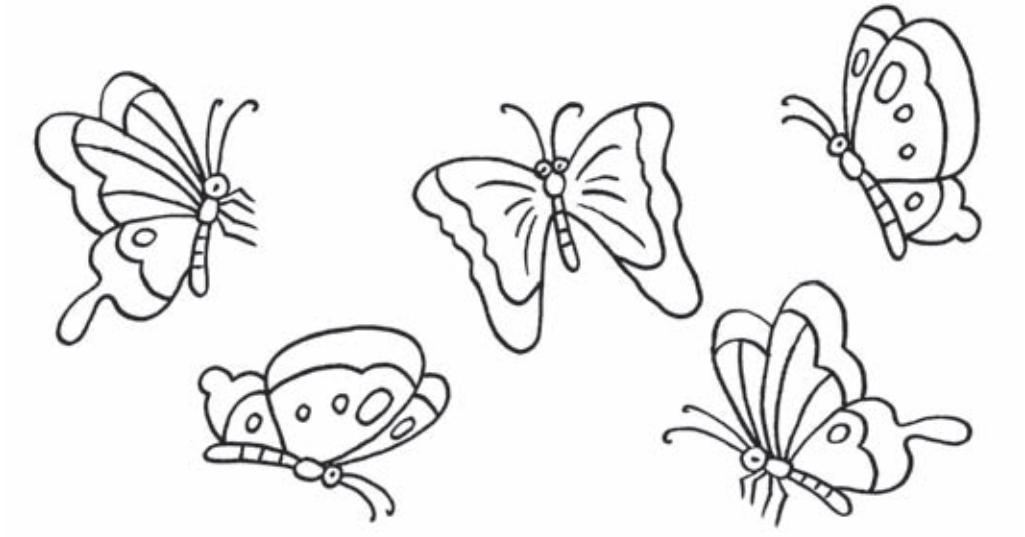

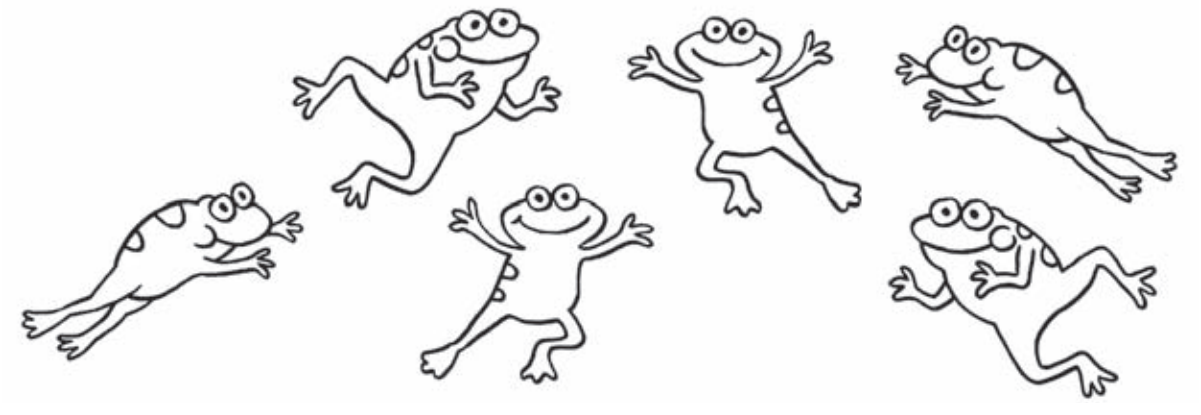

© 2012 Marshall Cavendish International (Singapore) Private Limited. Copying is permitted; see page ii.

Name: _____

Color 6.

1

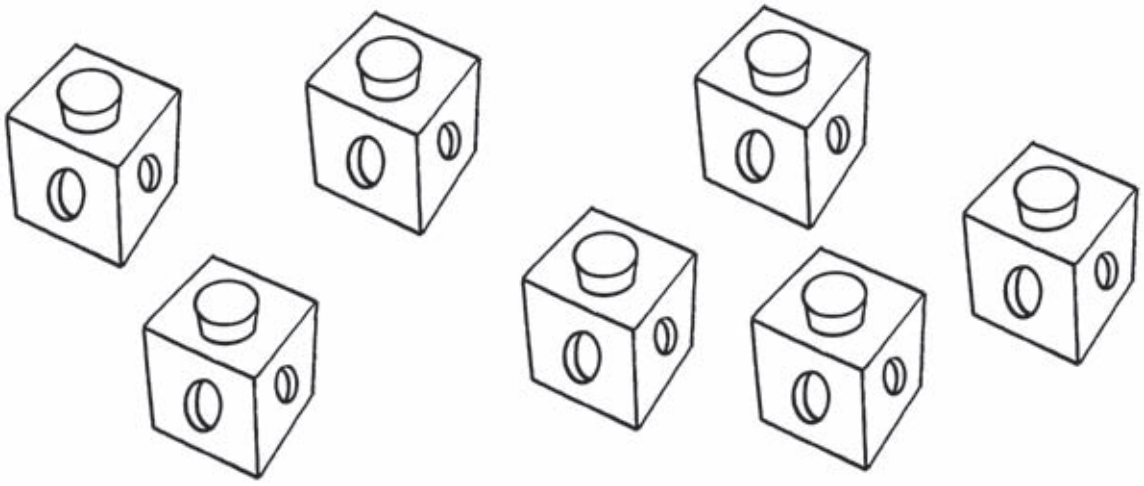

2

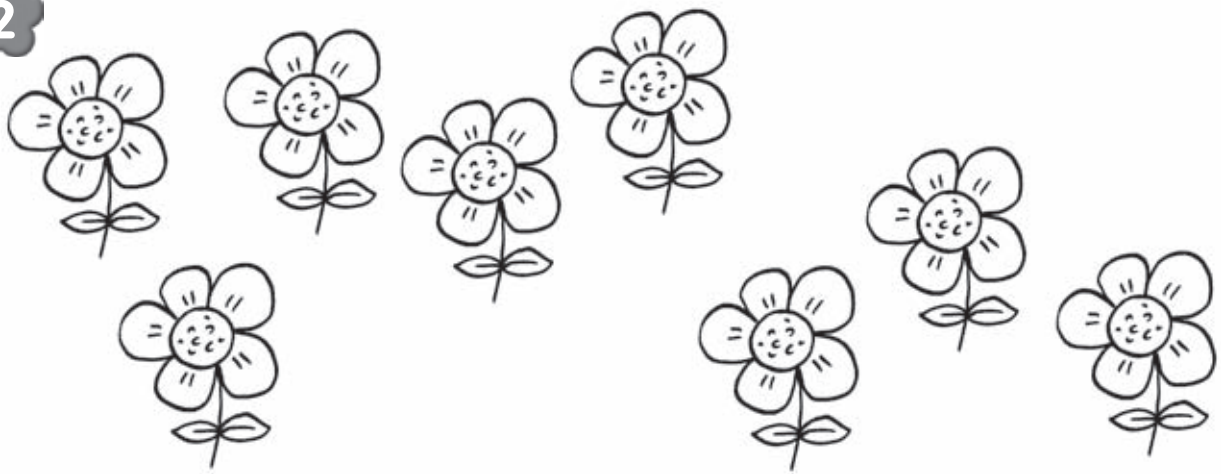

3

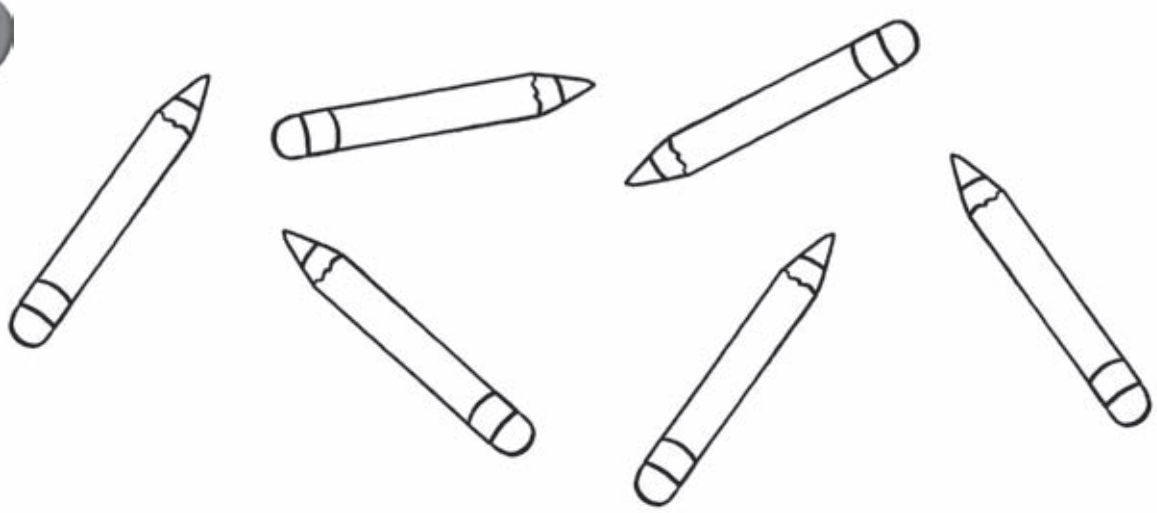

© 2012 Marshall Cavendish International (Singapore) Private Limited. Copying is permitted; see page ii.

Name: _____

Count. Write the number.

1

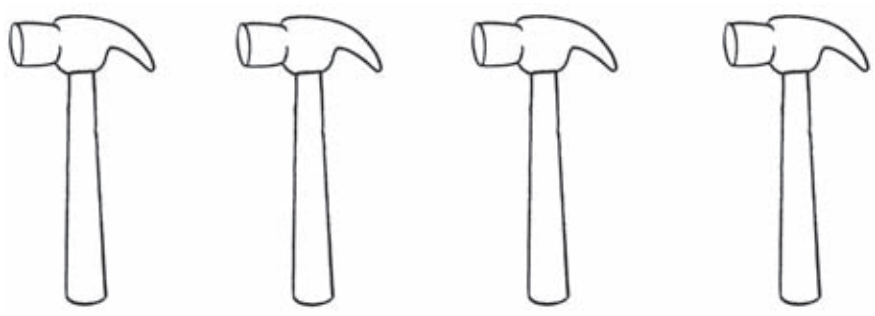

2

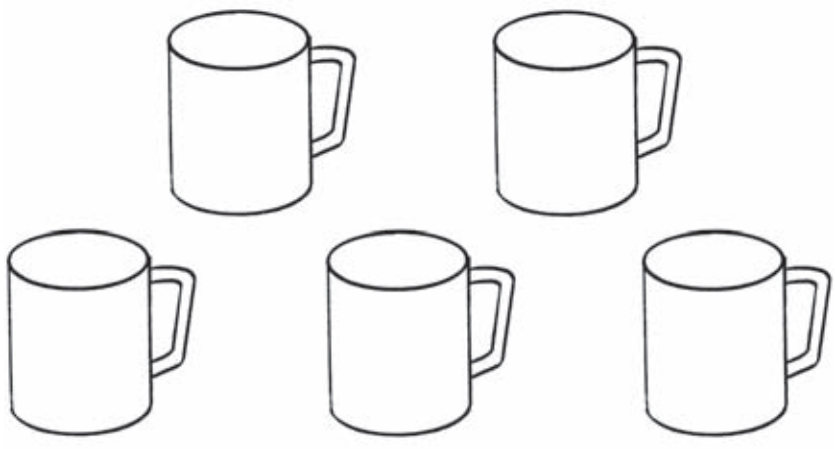

3

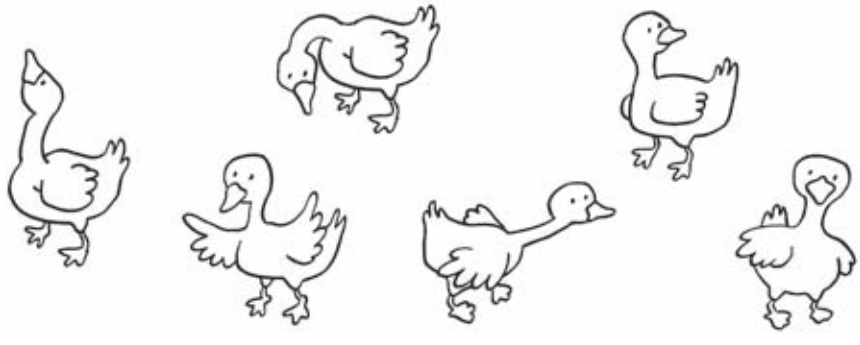

© 2012 Marshall Cavendish International (Singapore) Private Limited. Copying is permitted; see page ii.

Name: _____

Lesson 2 All About 7

Does it have 7? Put a ✔.

1

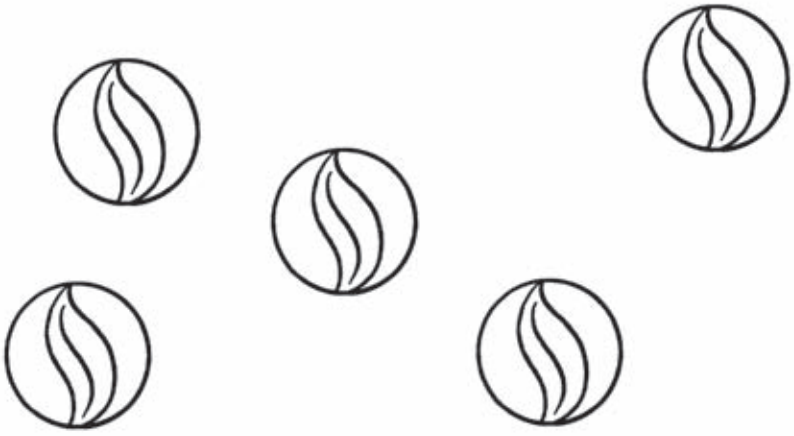

2

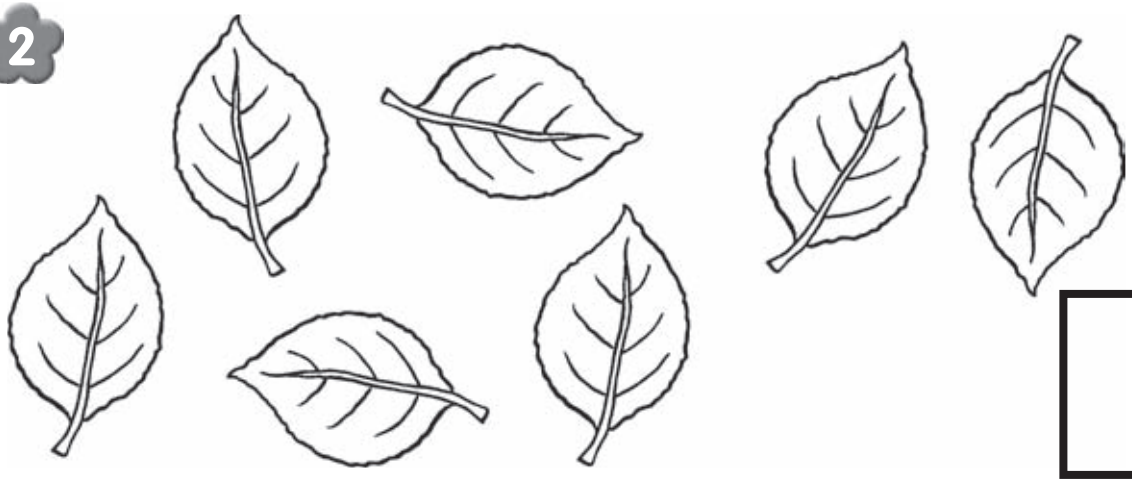

3

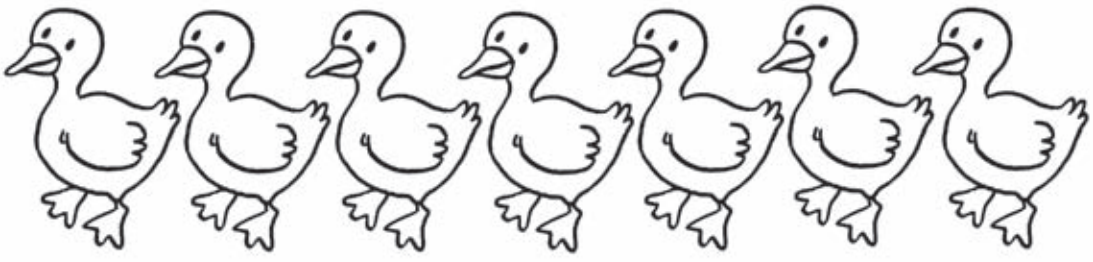

© 2012 Marshall Cavendish International (Singapore) Private Limited. Copying is permitted; see page ii.

Name: _____

Find 7 animals of the same kind. Color.

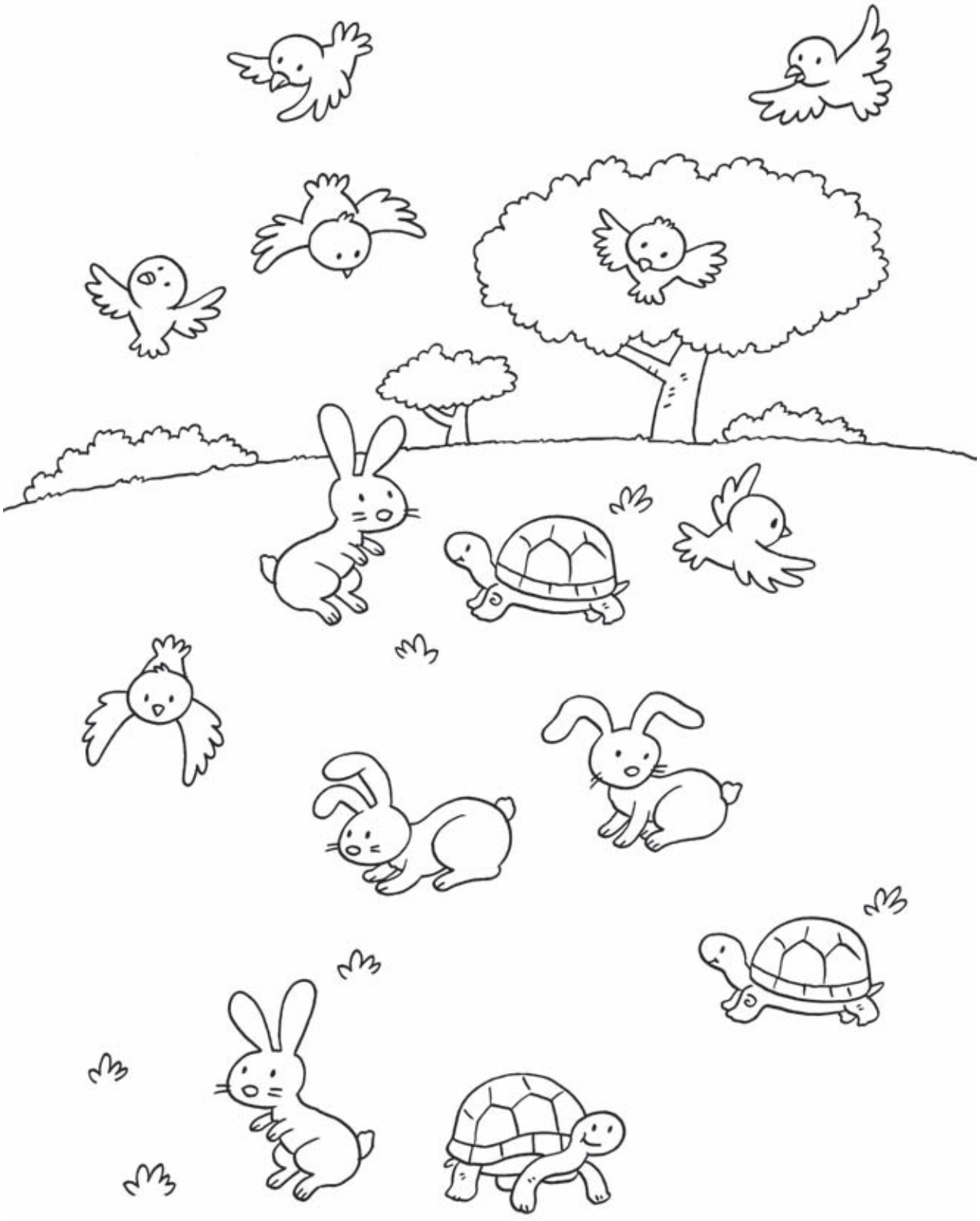

© 2012 Marshall Cavendish International (Singapore) Private Limited. Copying is permitted; see page ii.

Name: _____

Count. Write the number.

1

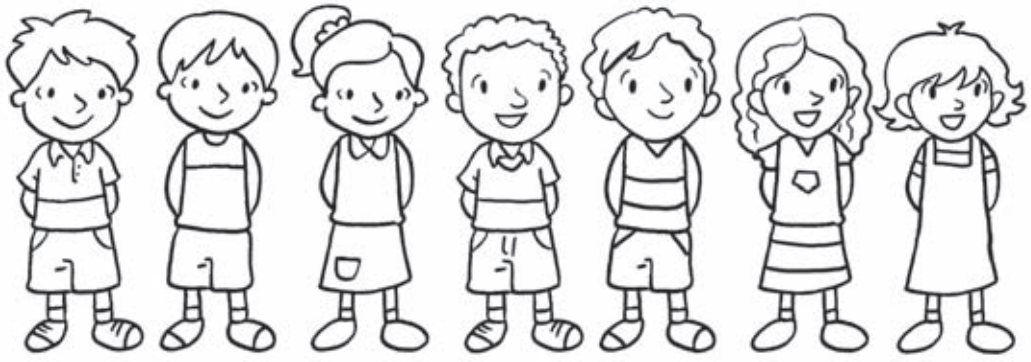

2

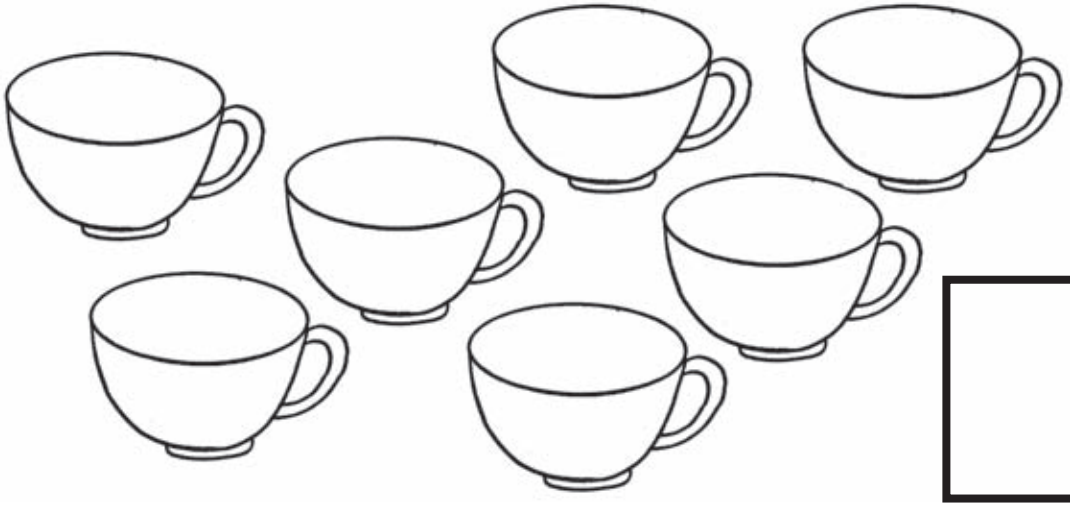

3

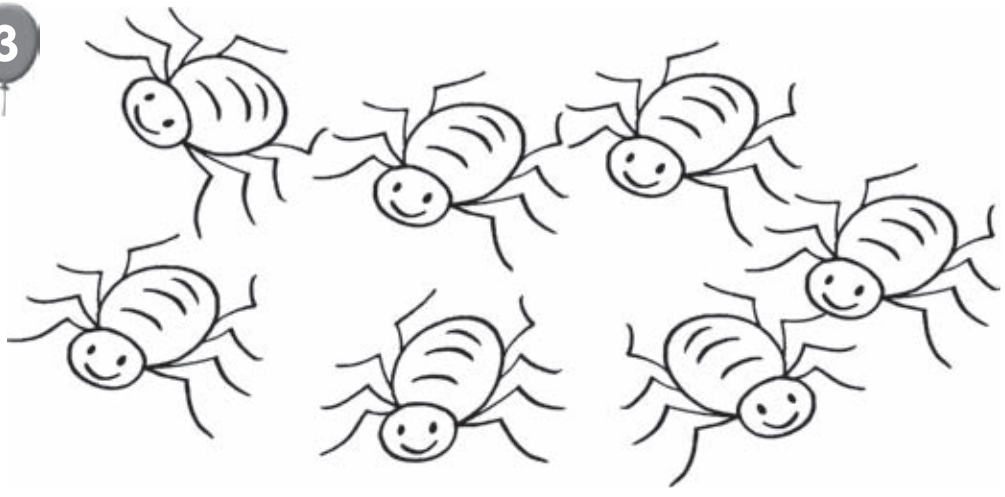

© 2012 Marshall Cavendish International (Singapore) Private Limited. Copying is permitted; see page ii.

Name: _____

Lesson 3 All About 8

Color 8.

1

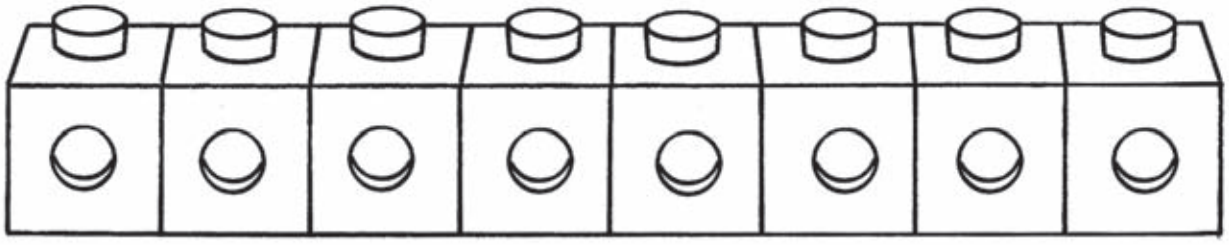

2

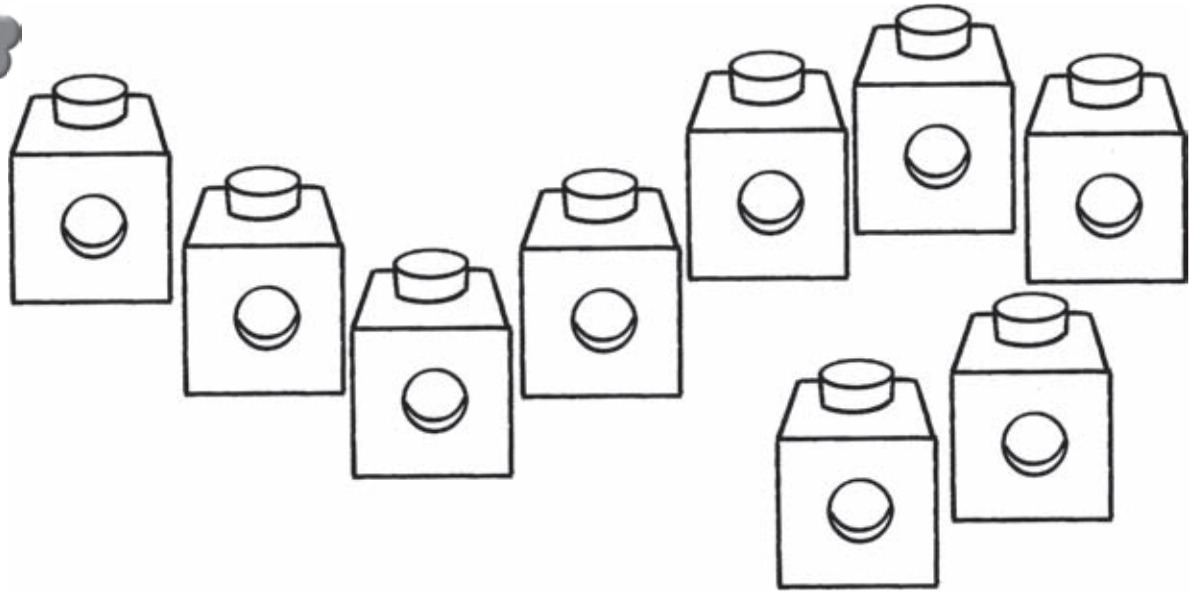

3

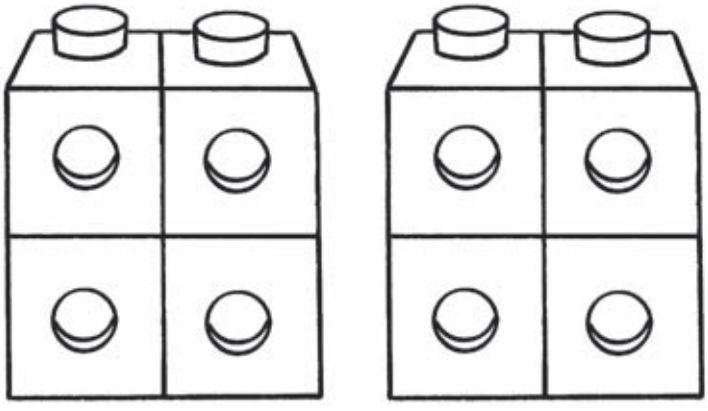

© 2012 Marshall Cavendish International (Singapore) Private Limited. Copying is permitted; see page ii.

Name: _____

Draw to make 8.

1

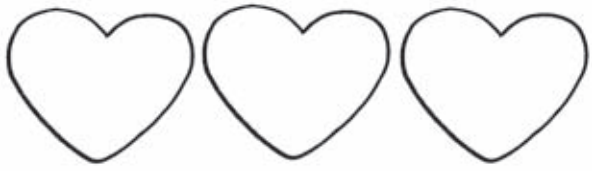

2

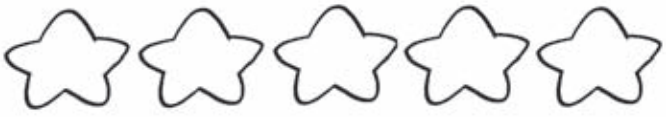

3

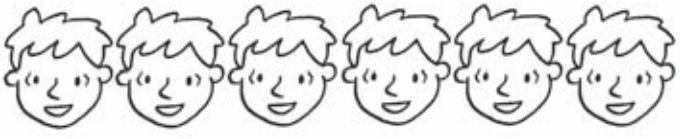

© 2012 Marshall Cavendish International (Singapore) Private Limited. Copying is permitted; see page ii.

Name: _____

Match.

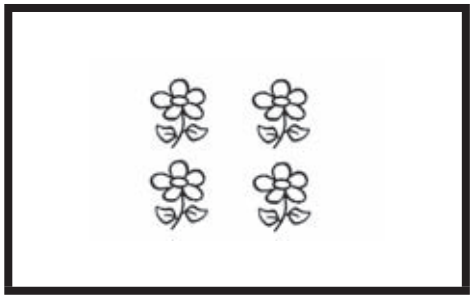

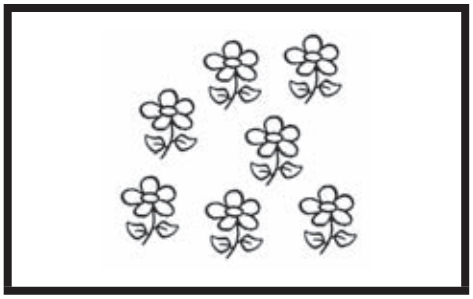

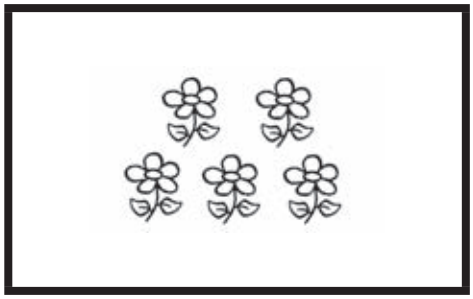

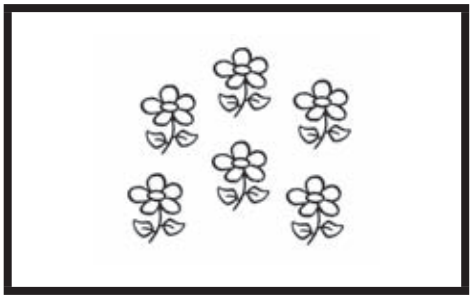

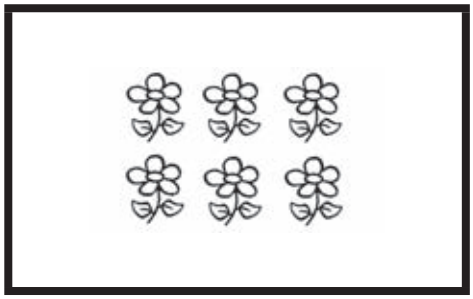

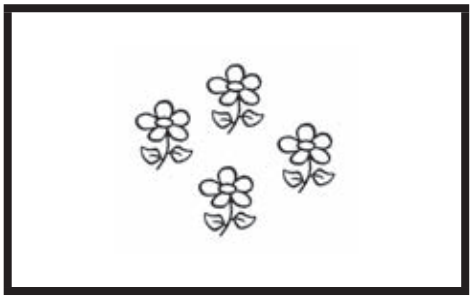

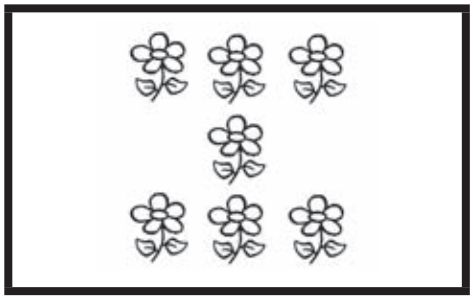

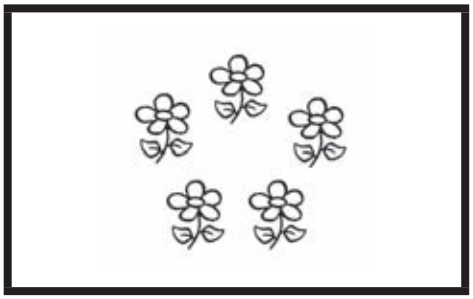

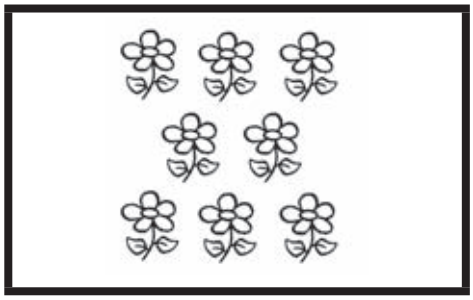

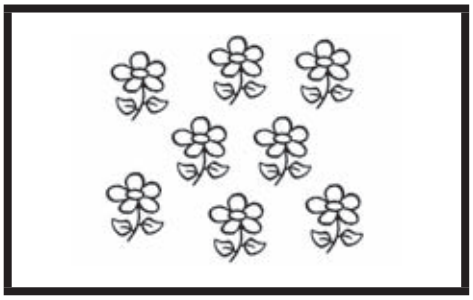

© 2012 Marshall Cavendish International (Singapore) Private Limited. Copying is permitted; see page ii.

Name: _____

Lesson 4 Numbers 0 to 9

Color the group with more. Circle the group with less.

1

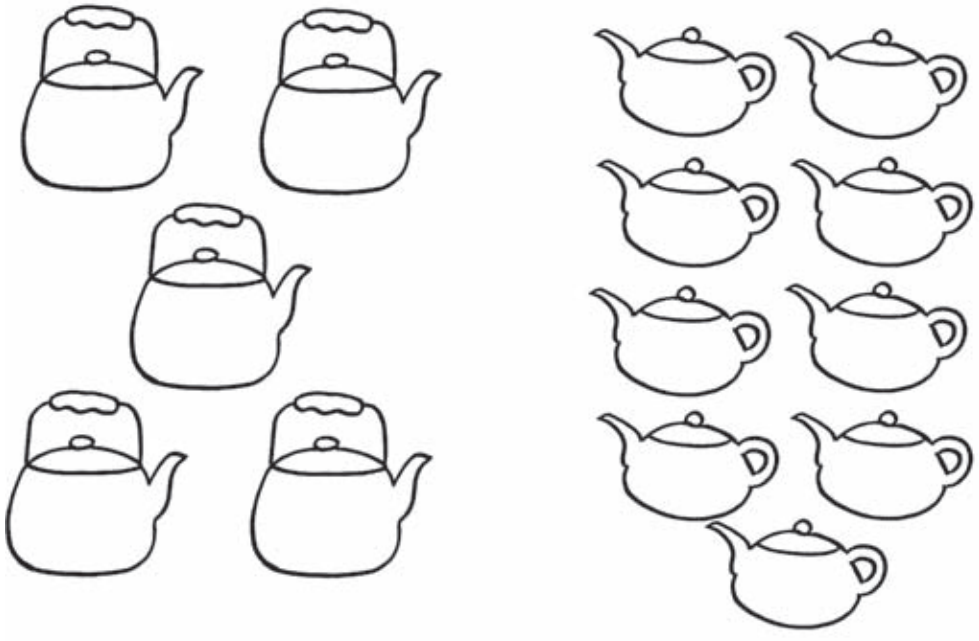

2

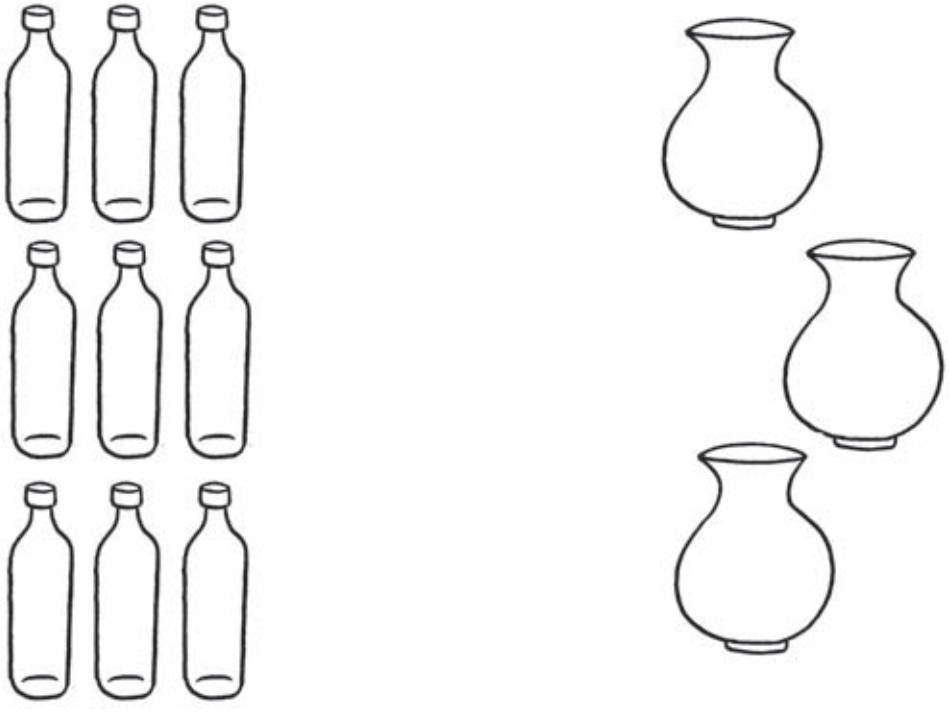

© 2012 Marshall Cavendish International (Singapore) Private Limited. Copying is permitted; see page ii.

Name: _____

Draw to make 9.

1

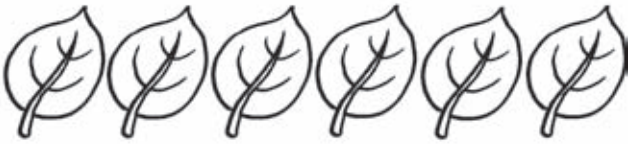

2

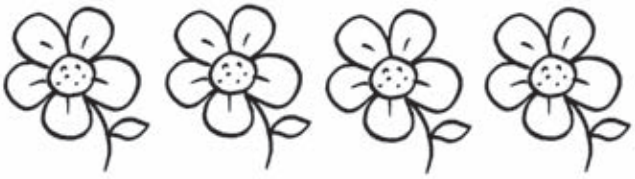

3

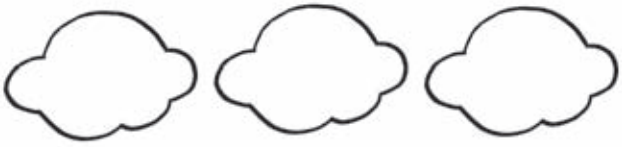

© 2012 Marshall Cavendish International (Singapore) Private Limited. Copying is permitted; see page ii.

Name: _____

Complete the number sequence.

1

4		6	7	8

2

2	3	4		6

3

5		7	8	

4

	3		5	

© 2012 Marshall Cavendish International (Singapore) Private Limited. Copying is permitted; see page ii.

Name: _____

Lesson 5 Pairing Sets with Numbers

Count how many . Draw 1 more .

1

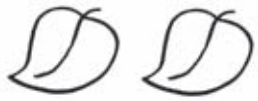

There are _____ . There are _____ .

Count how many . Draw 1 less .

2

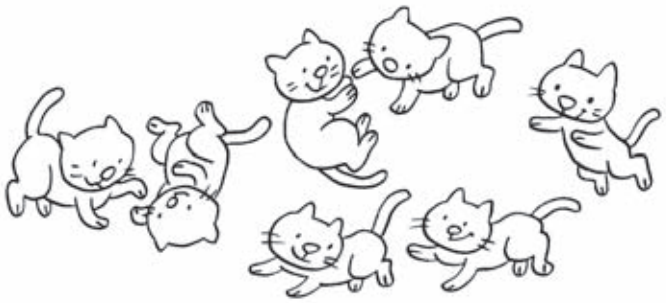

There are _____ . There are _____ .

© 2012 Marshall Cavendish International (Singapore) Private Limited. Copying is permitted; see page ii.

Name: _____

Color the group with more. Circle the group with less. Write the number of each group in the box.

1

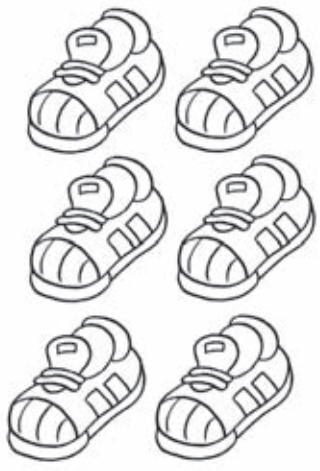

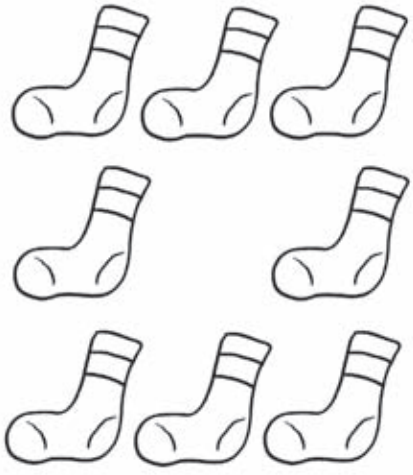

2

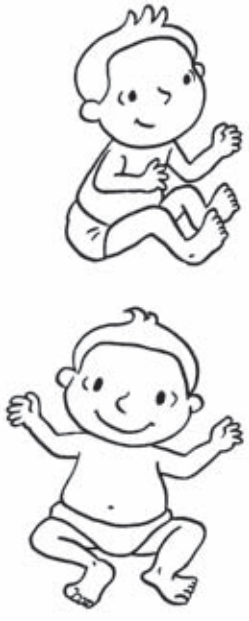

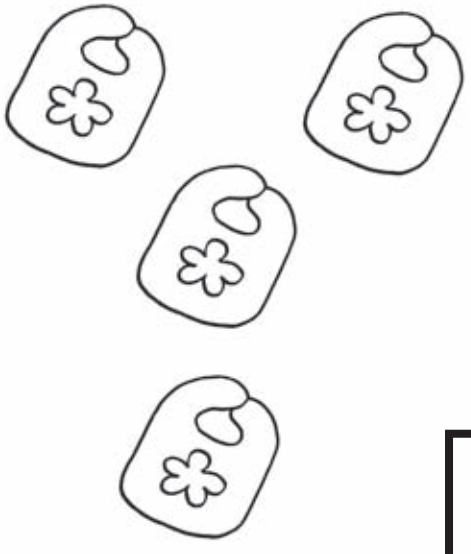

© 2012 Marshall Cavendish International (Singapore) Private Limited. Copying is permitted; see page ii.

Name: _____

Match.

9	•	•	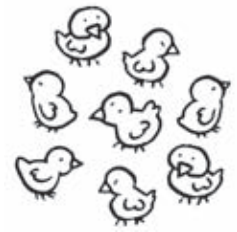
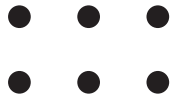	•	•	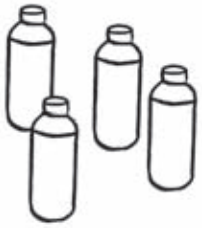
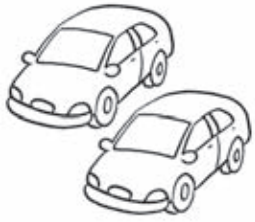	•	•	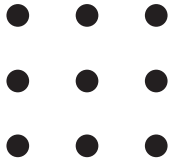
8	•	•	2
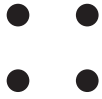	•	•	6

© 2012 Marshall Cavendish International (Singapore) Private Limited. Copying is permitted; see page ii.

Name: _____

Lesson 6 Pairing One-to-One

Read and count. Color *yes* or *no*.

1

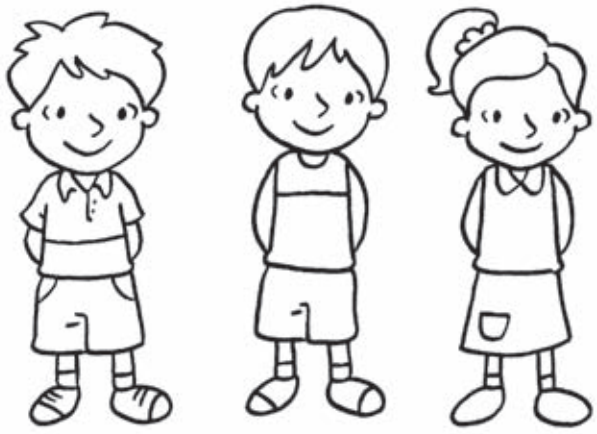

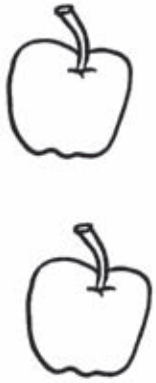

Are there enough 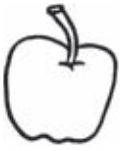 for 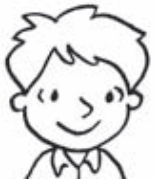 ?

yes
no

2

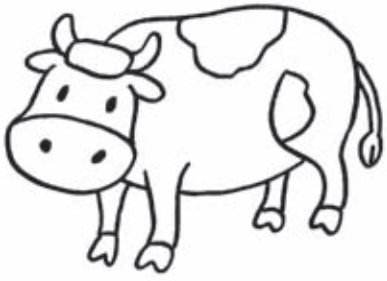

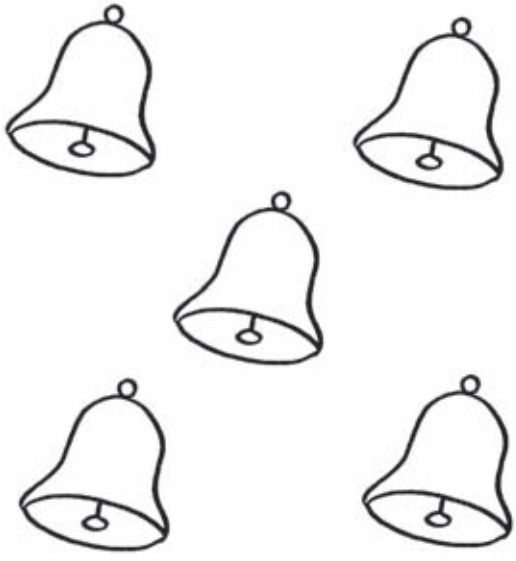

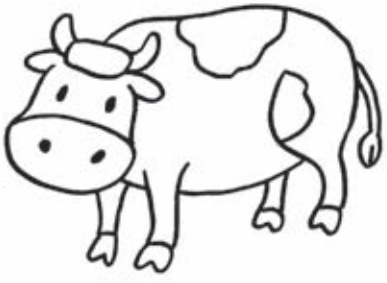

Are there enough 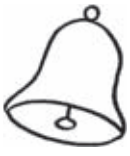 for 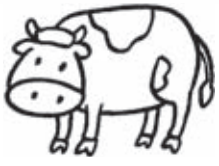 ?

yes
no

© 2012 Marshall Cavendish International (Singapore) Private Limited. Copying is permitted; see page ii.

Name: _____

Circle, count, and write.

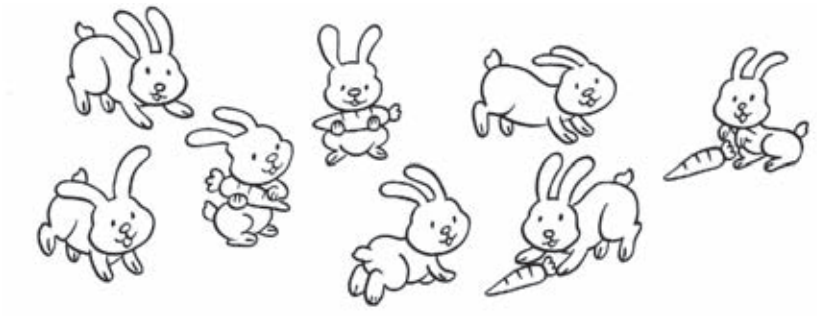

There are carrots for 4 rabbits.

How many rabbits will be hungry? _____

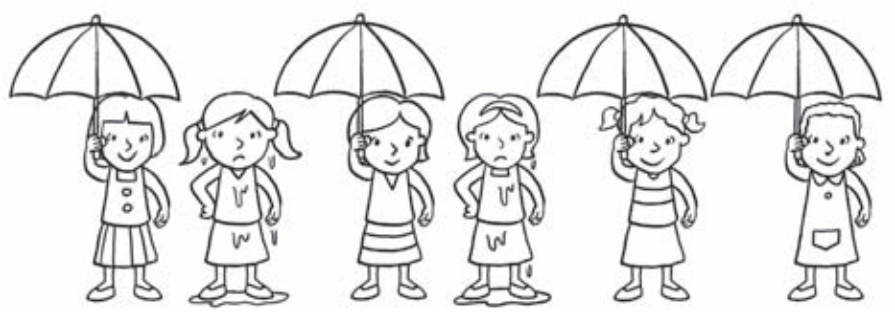

4 girls have umbrellas.

How many girls will get wet? _____

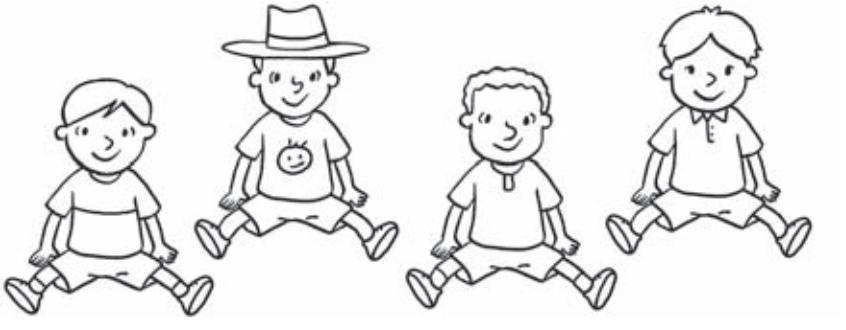

There are 4 boys.

How many hats are needed to cover their heads? _____

© 2012 Marshall Cavendish International (Singapore) Private Limited. Copying is permitted; see page ii.