Name: _____

CHAPTER 6 Numbers 0 to 20

Lesson 1 All About 10

Count and write.

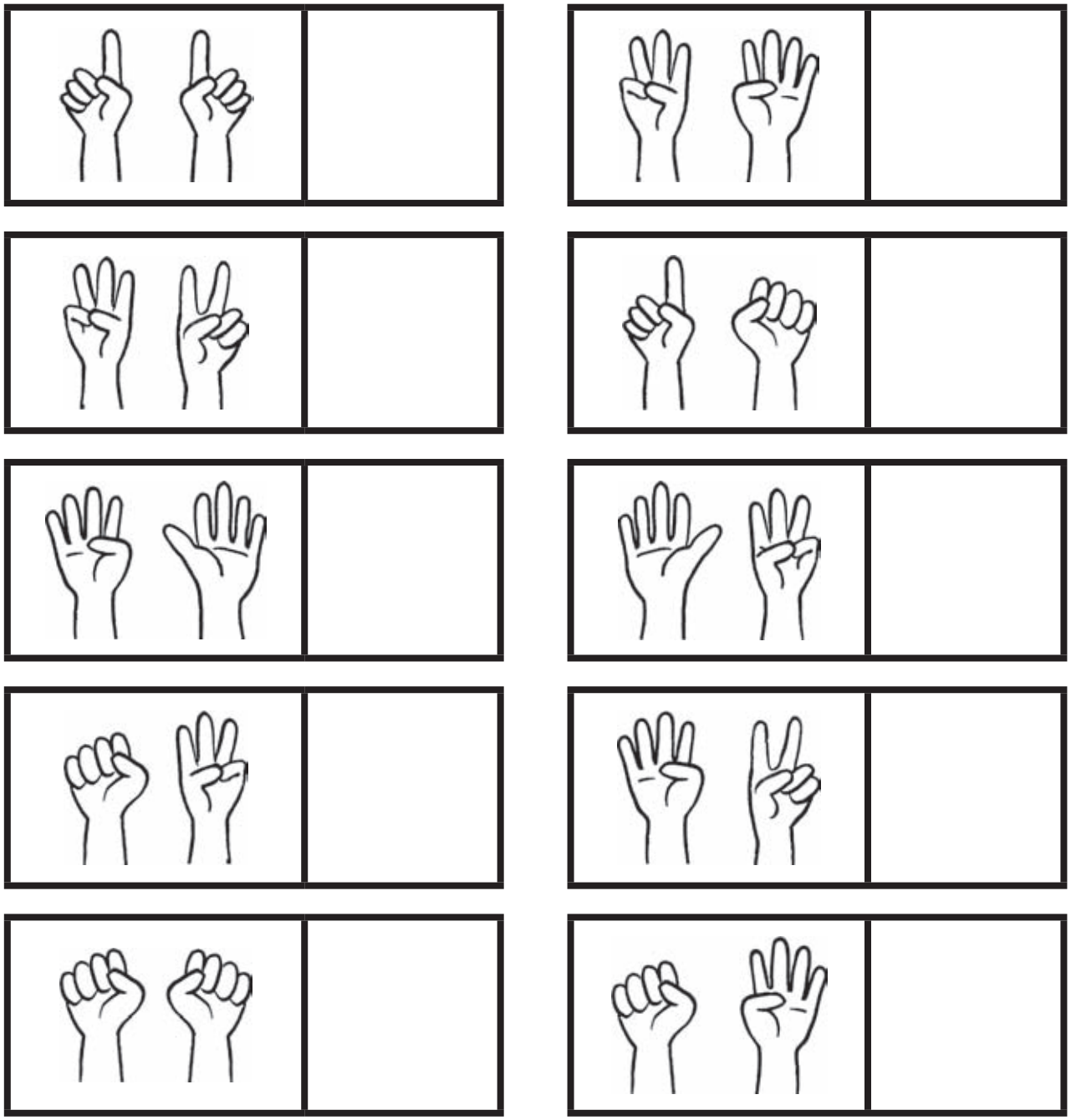

© 2012 Marshall Cavendish International (Singapore) Private Limited. Copying is permitted; see page ii.

Name: _____

Which has more than 10? Color.

1

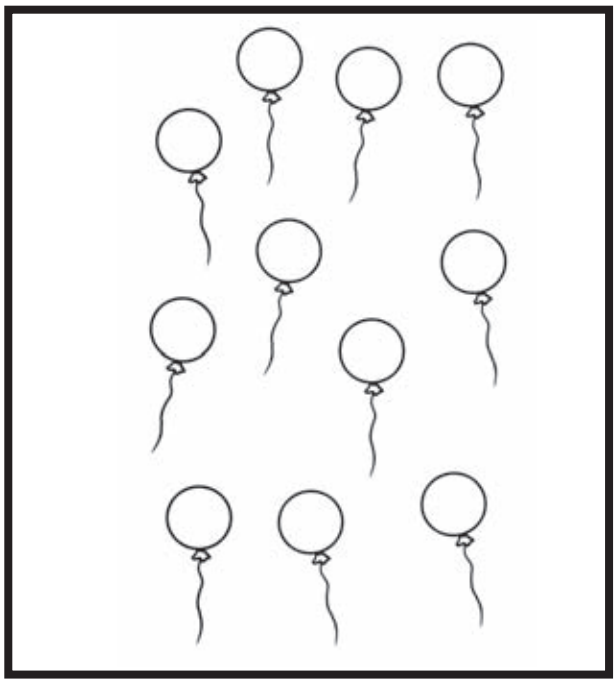

2

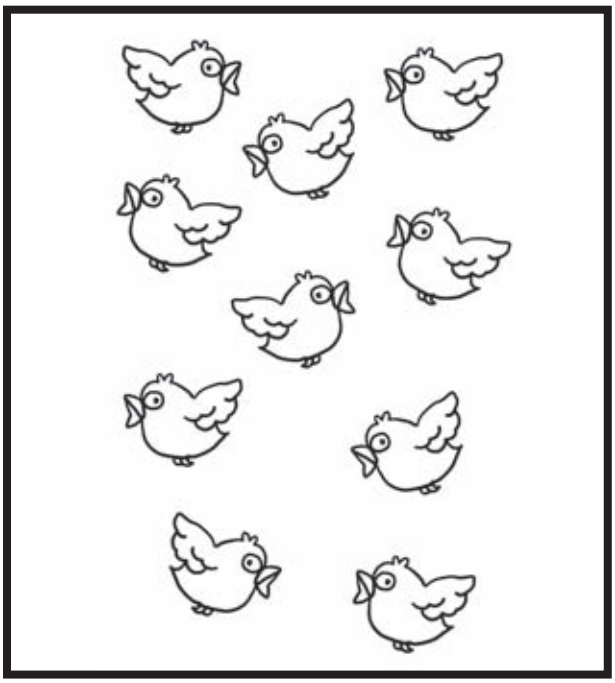

3

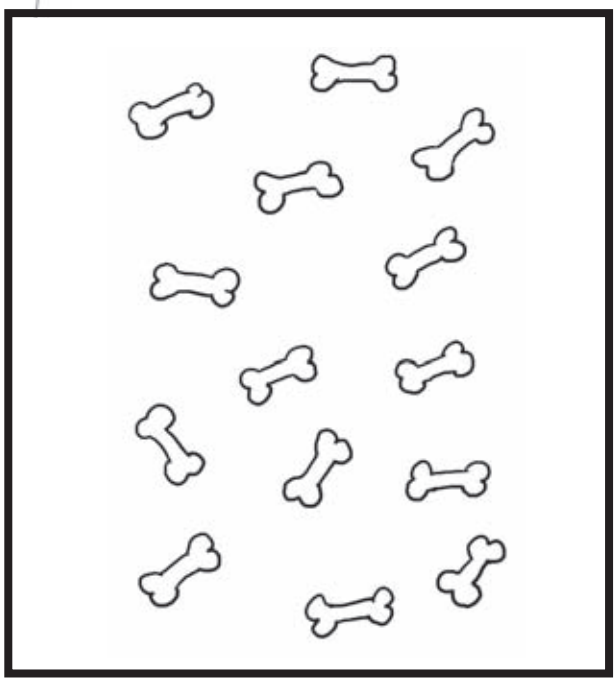

4

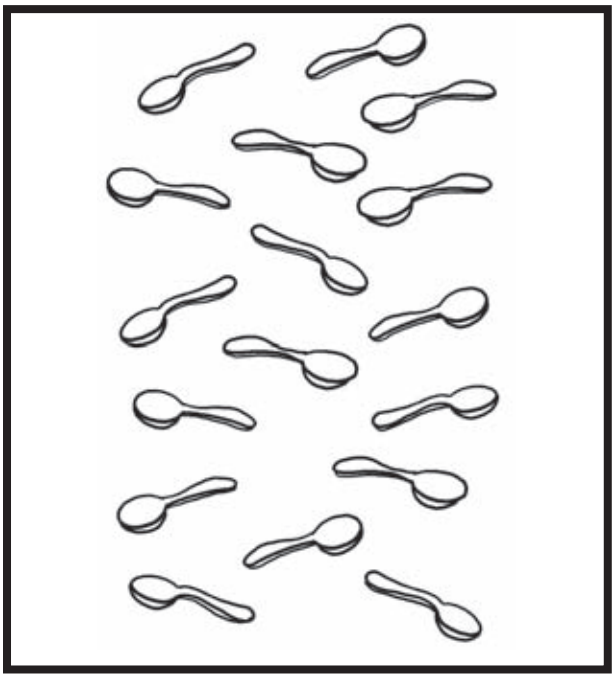

© 2012 Marshall Cavendish International (Singapore) Private Limited. Copying is permitted; see page ii.

Name: _____

Count and write.

1

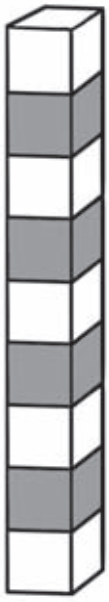

2

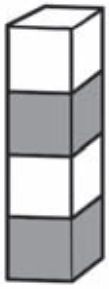

3

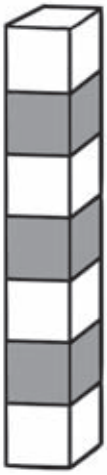

4

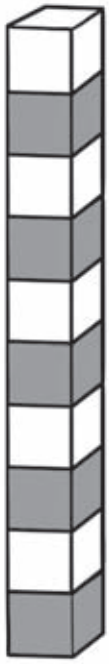

© 2012 Marshall Cavendish International (Singapore) Private Limited. Copying is permitted; see page ii.

Name: _____

Lesson 2 Numbers 10 to 12

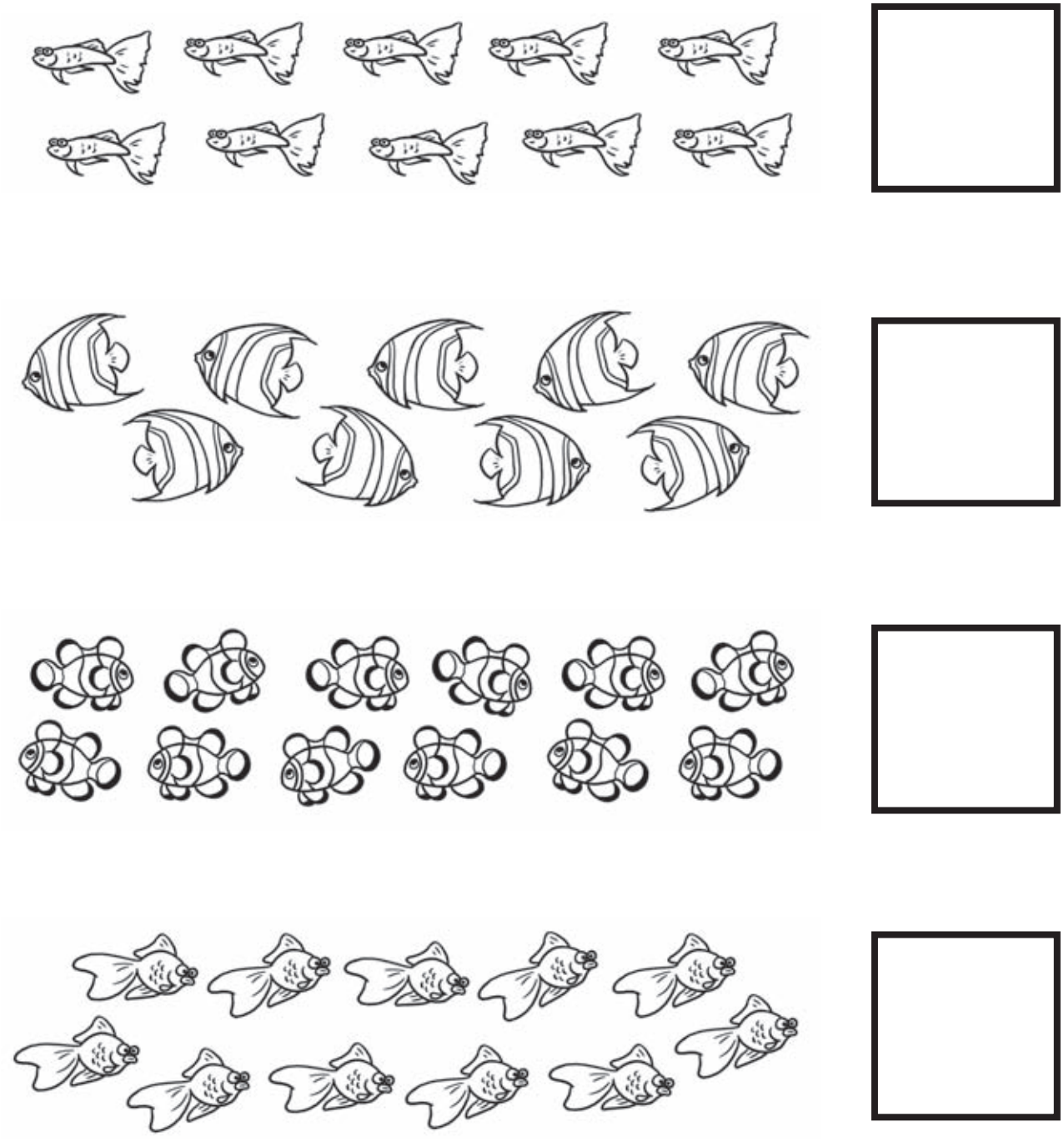

Count and write. Color the group with the greatest number blue. Color the group with the least number yellow.

© 2012 Marshall Cavendish International (Singapore) Private Limited. Copying is permitted; see page ii.

Name: _____

Count and write.

1

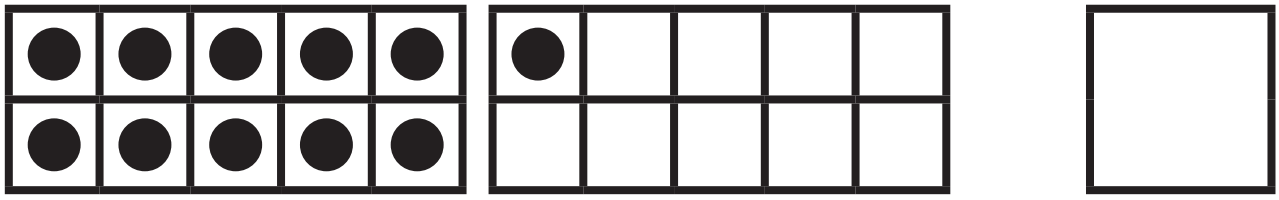

2

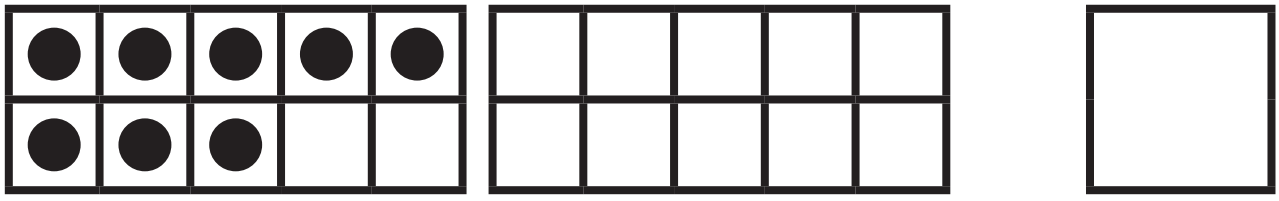

3

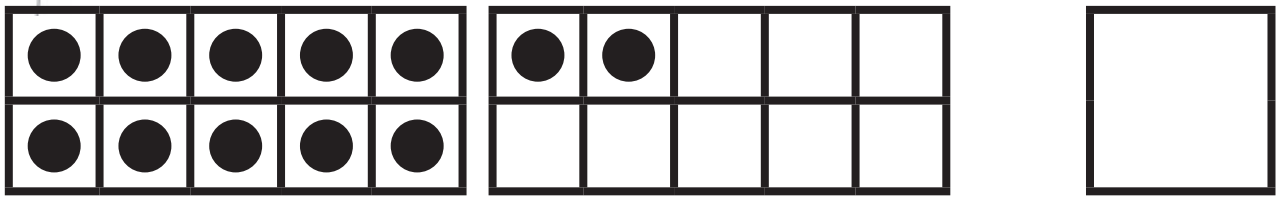

4

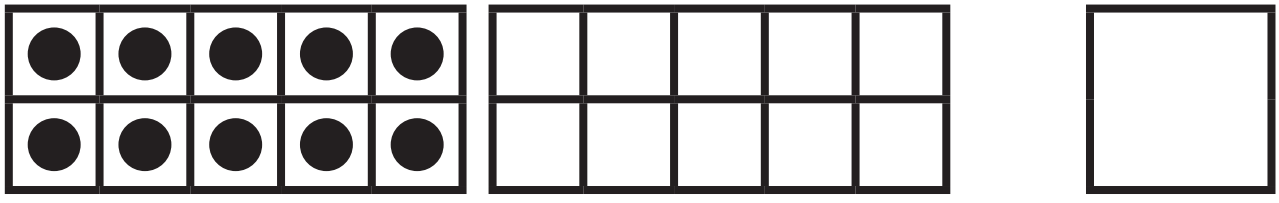

5

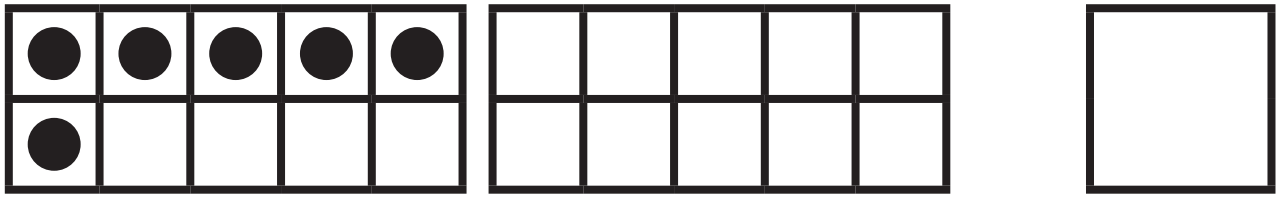

© 2012 Marshall Cavendish International (Singapore) Private Limited. Copying is permitted; see page ii.

Name: _____

Lesson 3 Numbers 13 to 16

Draw ◯.

1

13

2

14

3

15

4

16

© 2012 Marshall Cavendish International (Singapore) Private Limited. Copying is permitted; see page ii.

Name: _____

Match.

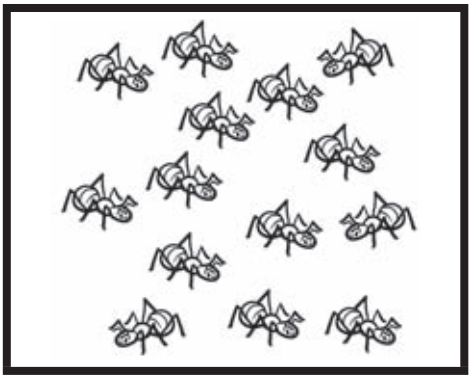

• • 13

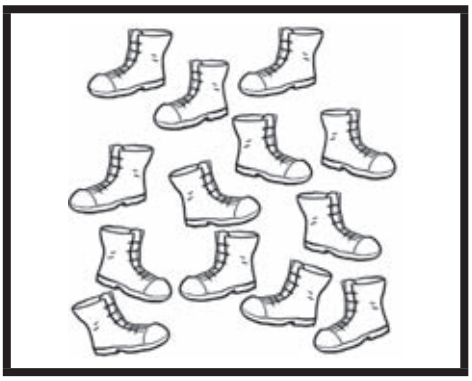

• • 14

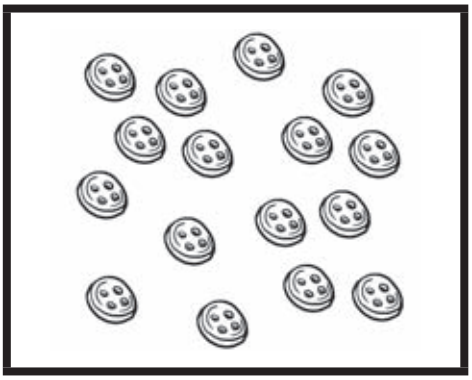

• • 15

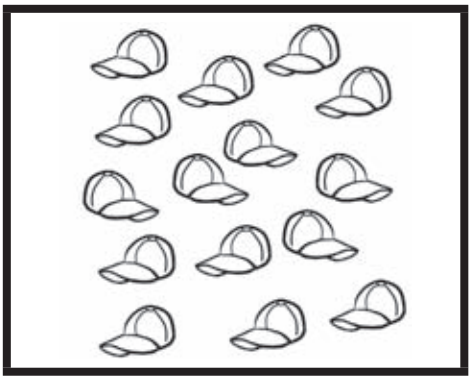

• • 16

© 2012 Marshall Cavendish International (Singapore) Private Limited. Copying is permitted; see page ii.

Name: _____

Lesson 4 **Numbers 17 to 20**

Complete the number sequence. Color.

1

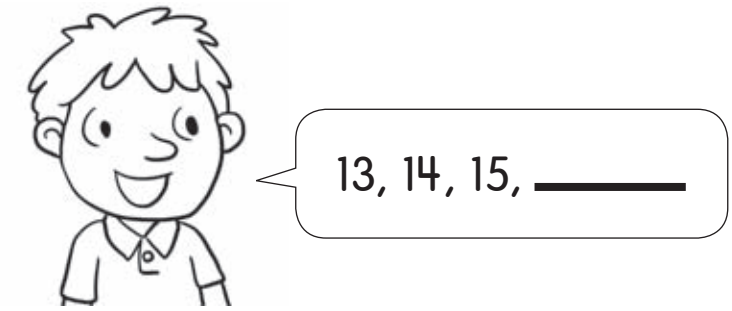

17	16	12	20

2

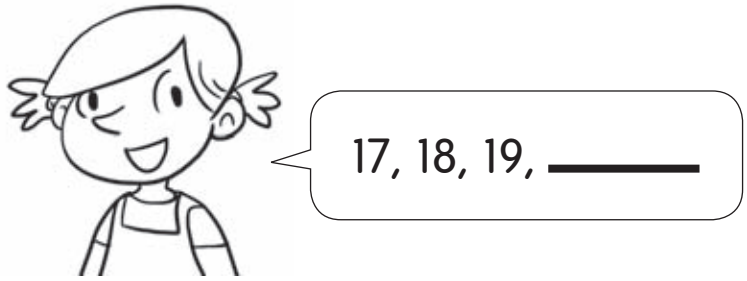

16	14	20	10

3

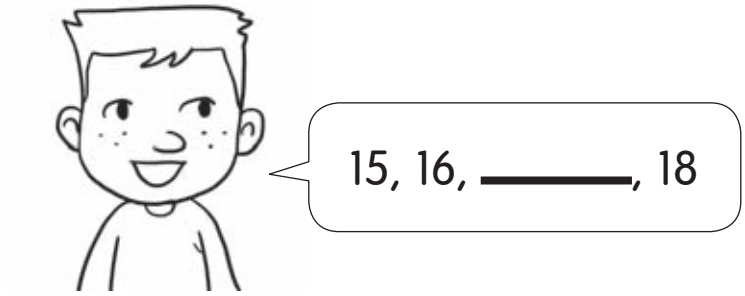

19	17	20	14

© 2012 Marshall Cavendish International (Singapore) Private Limited. Copying is permitted; see page ii.

Name: _____

Count and write.

1

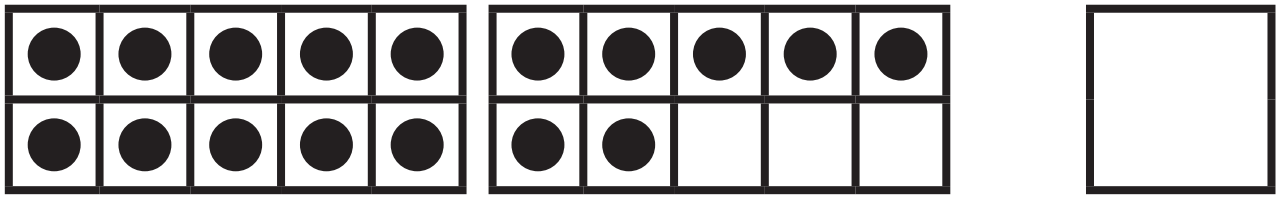

2

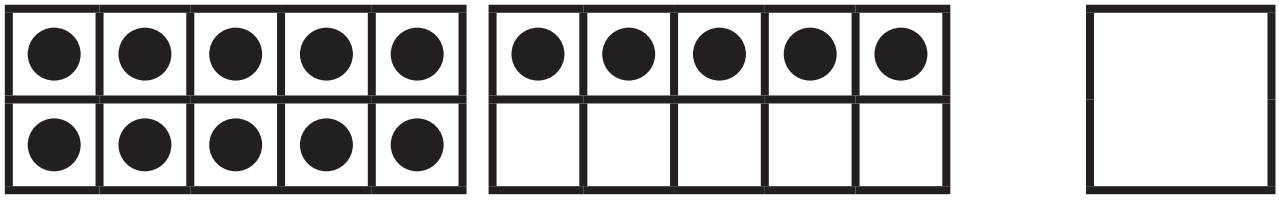

3

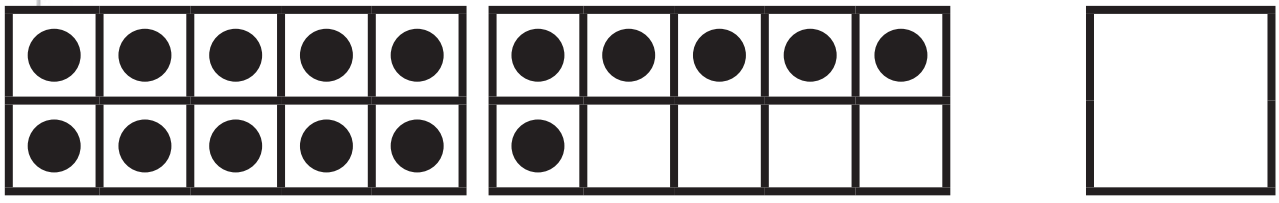

4

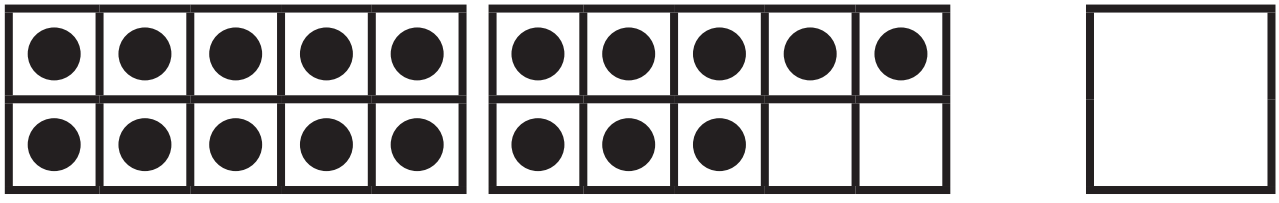

5

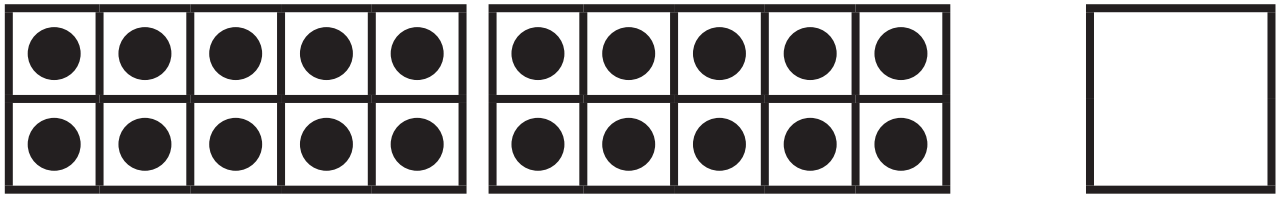

© 2012 Marshall Cavendish International (Singapore) Private Limited. Copying is permitted; see page ii.

Name: _____

Lesson 5 Compare and Order

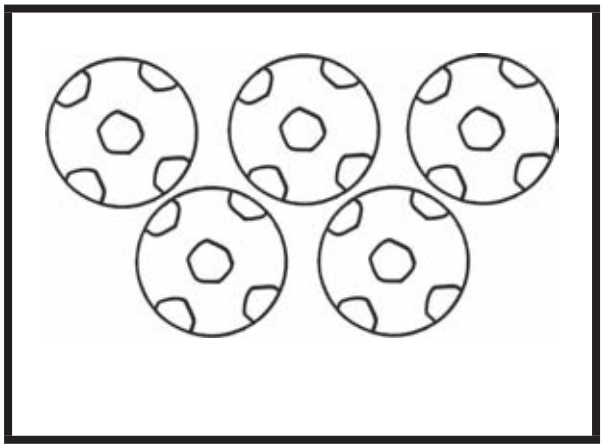

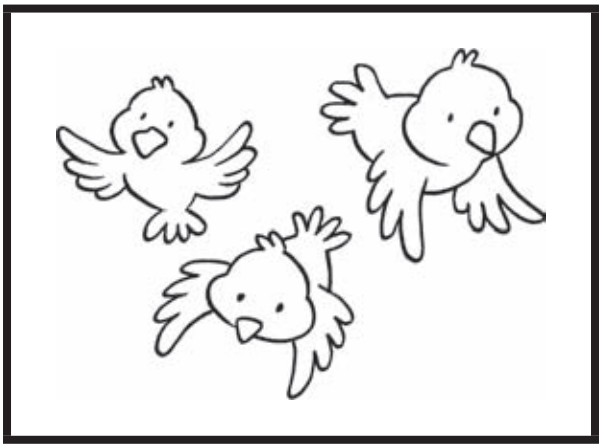

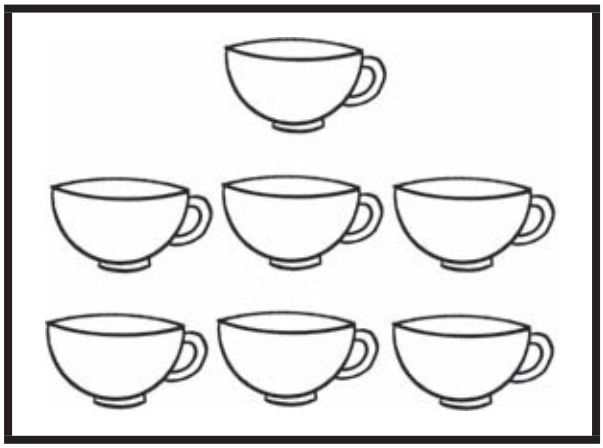

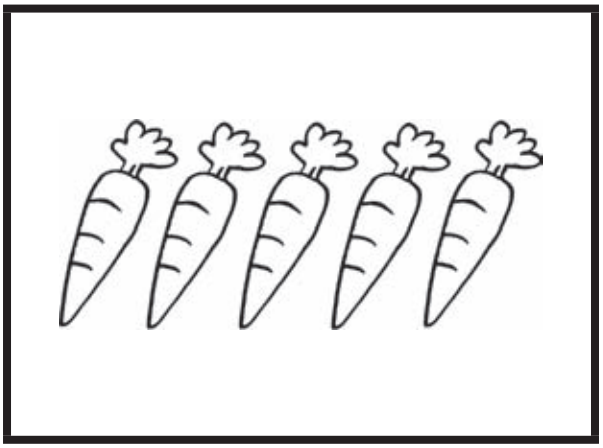

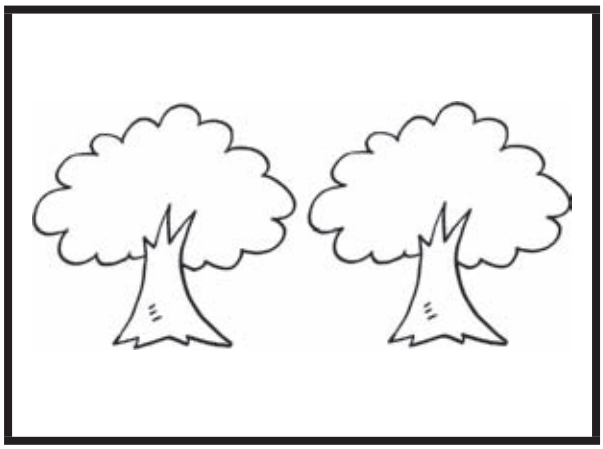

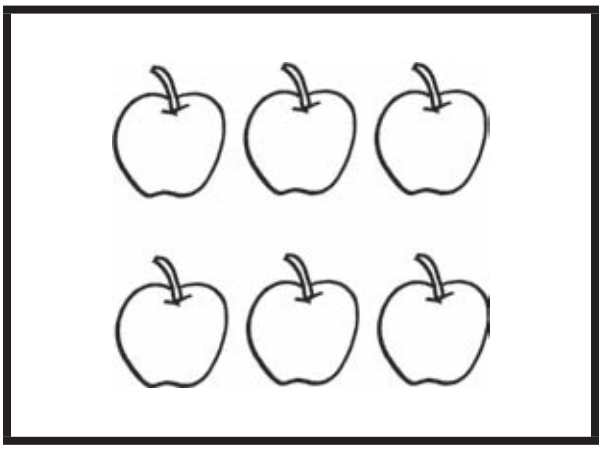

Make an X if the groups show more than 5.
Circle the groups that are less than 5.
Color the groups that are the same as 5.

© 2012 Marshall Cavendish International (Singapore) Private Limited. Copying is permitted; see page ii.

Name: _____

Count and write.

1

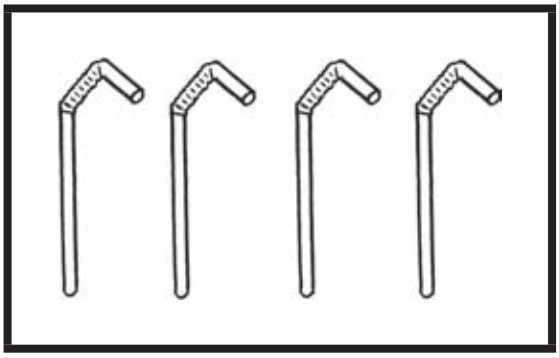

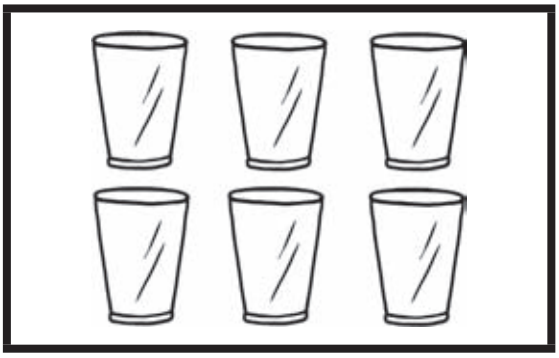

How many more straws do we need? _____

2

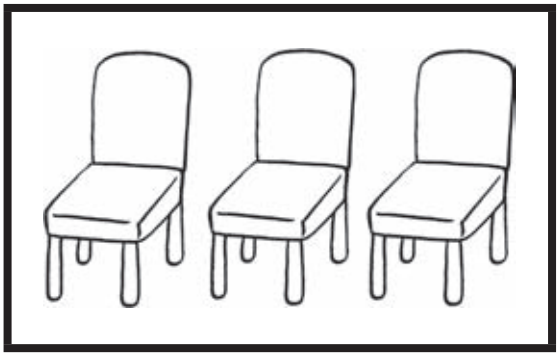

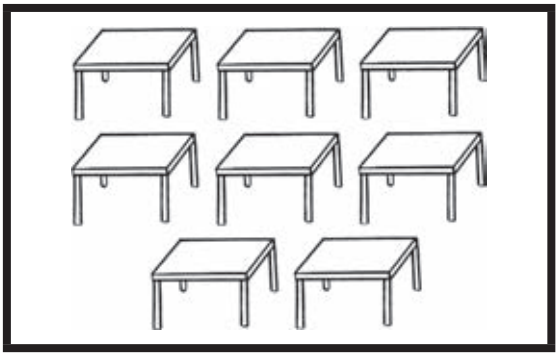

How many more chairs do we need? _____

3

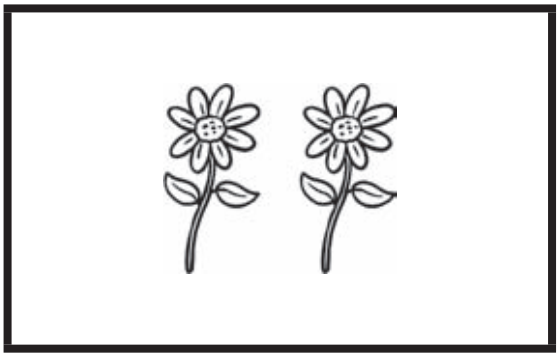

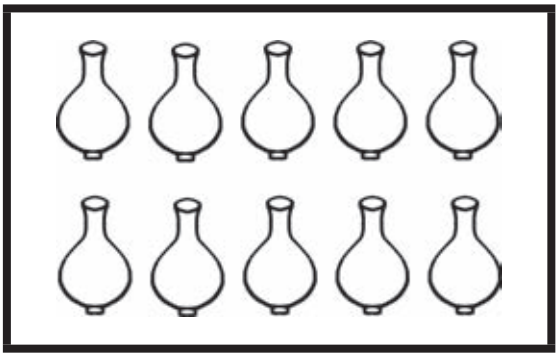

How many more flowers do we need? _____

© 2012 Marshall Cavendish International (Singapore) Private Limited. Copying is permitted; see page ii.